# L1HM ASSESSMENT SLIP 1 – Theory Paper

**Candidate Name:**

## Section 1 -

**Q1** If you were assessing the age of two horses by their teeth, which horse would you think is older? (1 mark)

**Horse A:**

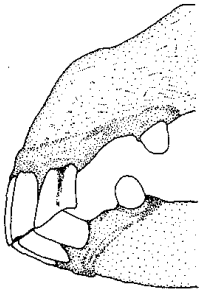

**Horse B:**

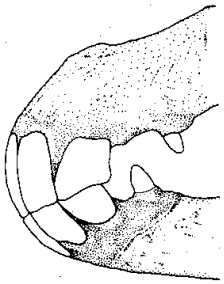

Tick the correct answer:

- ❑ Horse A is older
- ❑ Horse B is older

**Q2** Describe the action of a simple snaffle bit: (1 mark)

**Q3** Describe a reason for using bandages on the legs (1 mark)

**Q4** Describe the importance of using sufficient padding with bandages (1 mark)

**Q5** Describe the importance of applying even tension when applying bandages (1 mark)

**Q6** Describe a preventative measure for strangles and tetanus (1 mark)

**Q7** Describe a preventative measure for girth galls and saddle sores (1 mark)

**Q8** Describe a preventative measure for Azoturia/tying up (1 mark)

© 2011 Equestrian Australia

**Q9** Describe the uptake of water in the horse's digestive process (1 mark)

---

**Q10** Describe a function of fibre in the digestive process (1 mark)

---

**Q11** Describe an advantage and a disadvantage of oats (1 mark)

---

**Q12** Describe an advantage and a disadvantage of lucerne hay (1 mark)

---

**Q13** Name one reason to feed a dietary supplement (1 mark)

---

**Q14** Describe special care that may be required after a horse has been clipped (1 mark)

---

**Q15** Describe a behavioural and safety issue relating to ex-racehorses
(1 mark)

---

**Coach Educator Use Only**

Total Marks for *Section 1* - _____ out of 15
Total possible mark of 16 - **Pass Mark 12 (80%)**

## Section 2

**Q16**

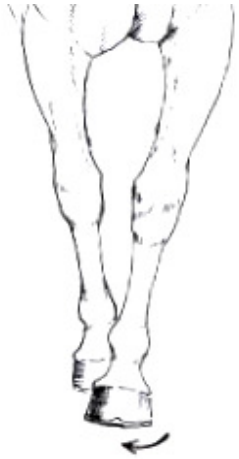

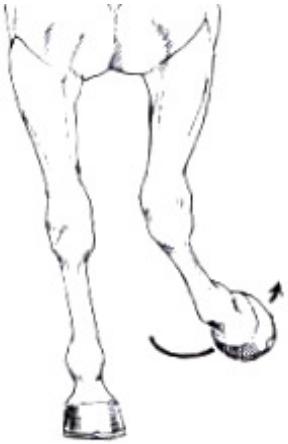

Correctly label these action defects:
(2 marks)

**A:** **B:**

**Q17** Describe TWO humane methods of restraint (2 marks)

**Q18** Describe dental wear and a resulting problems (2 marks)

**Q19** Describe TWO possible causes of respiratory infections/problems (2 marks)

**Q20** Name TWO dietary supplements (2 marks)

**Q21** Name a poisonous weed in your area and describe a symptom of poisoning (2 marks)

Name:

Symptom:

**Q22** Name TWO types of clip and the benefits or reasons for each (2 marks)

1:

2:

**Q23** Describe a possible effect of the following conformation defects: (2 marks)

Long toe with sloping pastern: _____

Short toe with upright pastern: _____

**Q24** Describe what causes sand colic and how it can be prevented (2 marks)

Cause: _____

Prevention: _____

**Q25** List TWO essential items for a first aid cupboard (2 marks)

**1:** _____ **2:** _____

**Coach Educator Use Only**

Total Marks for *Section 2* - _____ out of 20

Total possible mark of 16 - **Pass Mark 16 (80%)**

## Section 3

**Q26** Describe the correct method of measuring a horse with a measuring stick (3 marks)

Surface for measuring:

Horse's stance:

Part of the horse to measure:

**Q27**

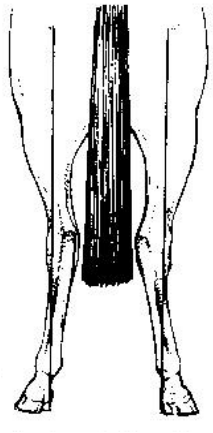

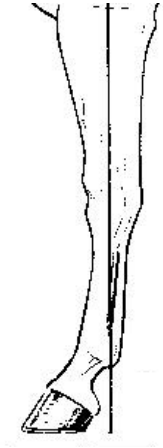

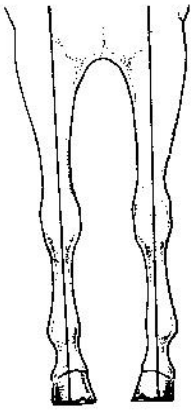

Correctly label these conformation faults: (3 marks)

**A:** **B:** **C:**

**Q28** Correctly label these snaffle bits: (4 marks)

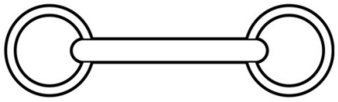

**A**

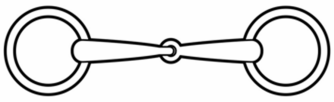

**B**

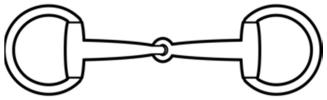

**C**

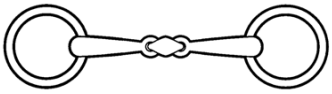

**D**

**Q29** Describe a cause of: (3 marks)

Laminitis/founder

Bruised sole

Corns

**Q30** Correctly label these non-snaffle bits: (4 marks)

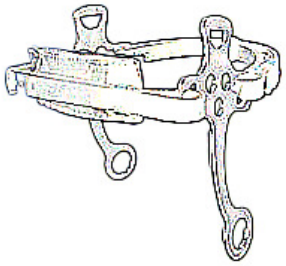

**A**

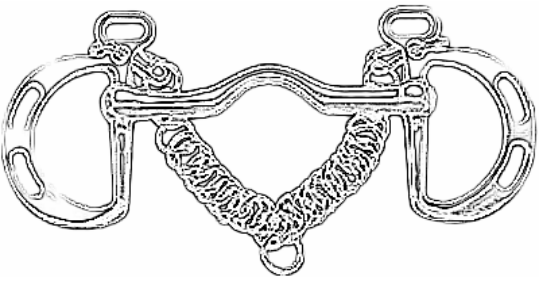

**B**

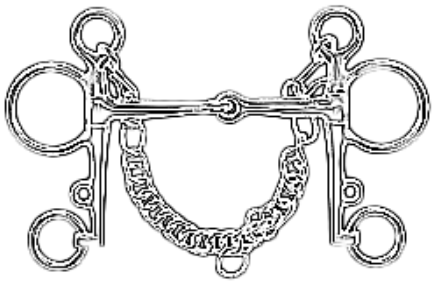

**C**

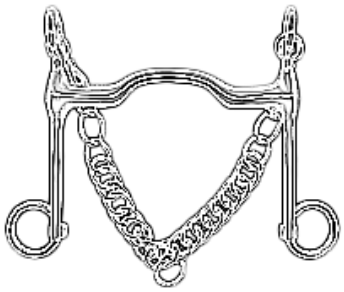

**D**

**Q31** Describe a preventative measure for THREE (only) of the following skin conditions: (3 marks)

Greasy heel/mud fever

Queensland itch/sweet itch

Rain Scald

Ringworm

**Q32** Describe a cause, a symptom and a preventative measure for travel sickness (3 marks)

A cause:

A symptom:

A prevention:

**Q33** Describe the role of the following in the horse's digestive process (5 marks)

Mouth and teeth

Saliva

Stomach

Small intestine

Large Intestine

**Q34** Describe the digestion of starch, protein and fat (3 marks)

starch:

protein:

fat:

**Q35** Describe how the following may affect dietary requirements (3 marks)

workload: _____

temperament: _____

weather: _____

**Q36**

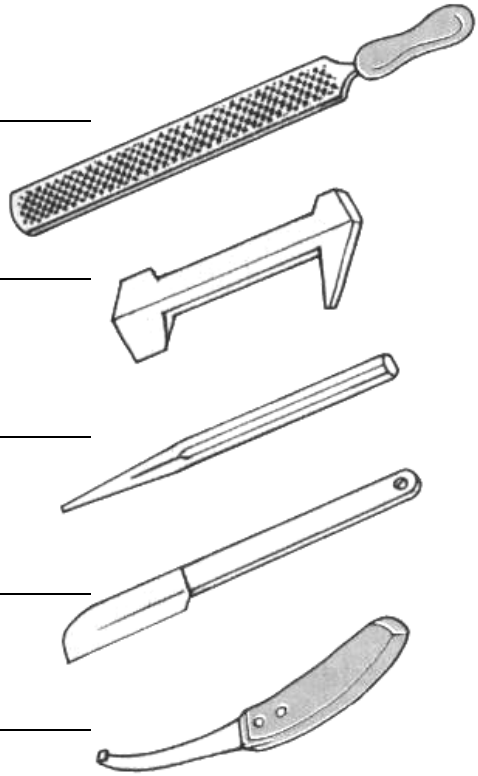

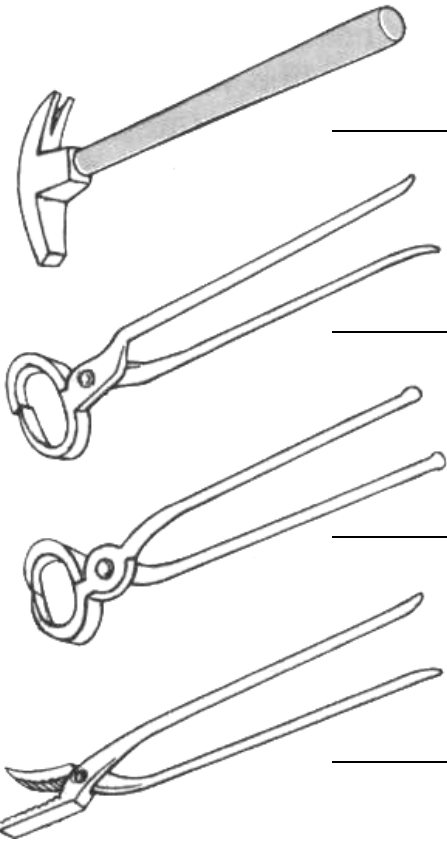

Name **SIX** of the following farriers tools (6 marks)

_____ _____

_____ _____

_____ _____

_____ _____

_____ _____

**Coach Educator Use Only**

Total Marks for *Section 3* - _____ out of 40

Total possible mark of 40 - **Pass Mark 32 (80%)**

# L1HM ASSESSMENT SLIP 1 – Theory Paper

1. The EA Coach Educator will discuss any incorrect answers with you at the time of marking.

2. If you do not achieve a mark of 80% or greater with your written answers, you will be allowed to re-sit this assessment in one week's time. 80% is the pass mark for this assessment task.

3. *Please ensure that the EA Coach Educator who supervised you during this assessment task completes the below declaration.*

| | |
|---|---|
| ❑ **COMPETENT** | Has demonstrated competence in all the tasks for Assessment Slip 1 "Theory Paper" according to the assessment criteria in the Level 1 Horse Management Certificate |
| ❑ **NOT YET COMPETENT** | Is not yet competent in all the tasks for Assessment Slip 1 – "Theory Paper" according to the assessment criteria in the Level 1 Horse Management Certificate |
| **Comments**<br><br>**If NYC what needs improvement before re-sitting assessment** | |

**Candidate Name:**_____

CE Name: _____ Level:_____

Assessment Venue:_____ Signature:_____

NOTE: CE's are advised to maintain own records / results of Candidates whom they have assessed.

If **Competent** sign summary on page 80.

If **Not Yet Competent** (NYC) please arrange further training and/or another assessment and download additional assessment slips from www.equestrian.org.au